Any Questions?

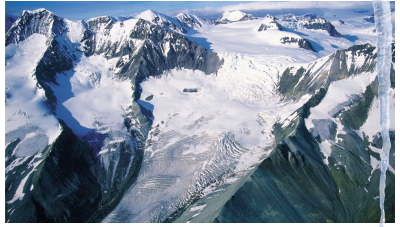

1

Glaciers

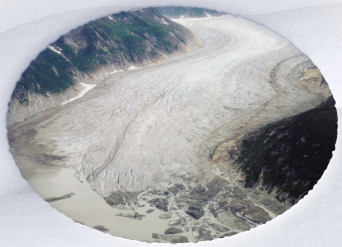

2

Glaciers

3

Glaciers

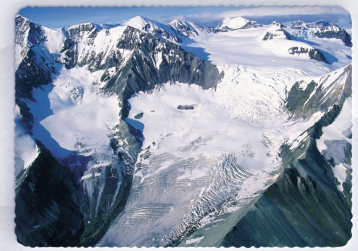

4

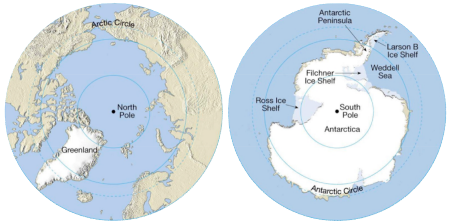

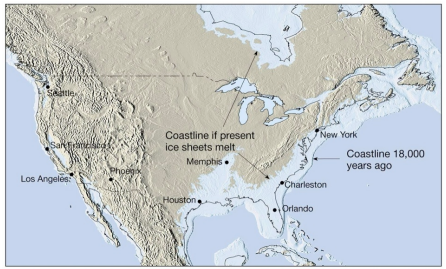

5

If the icecaps completely melted....

Copyright © 2005 Pearson Prentice Hall, Inc.

6

Ice from Snow

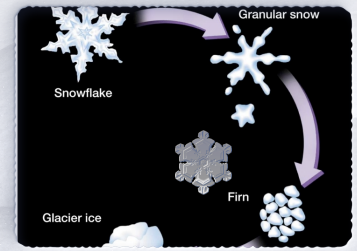

7

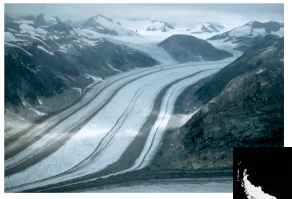

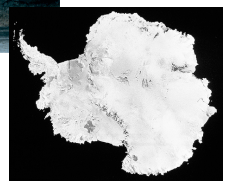

8

Valley Glacier Dynamics

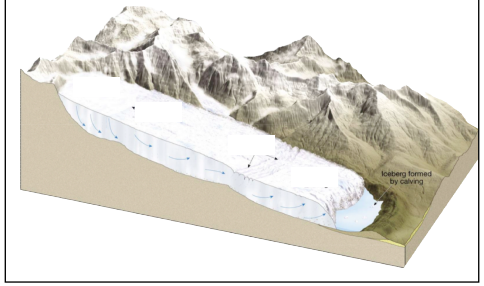

9

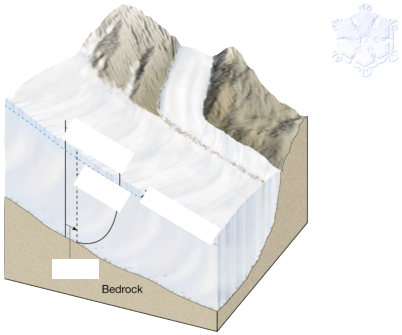

10

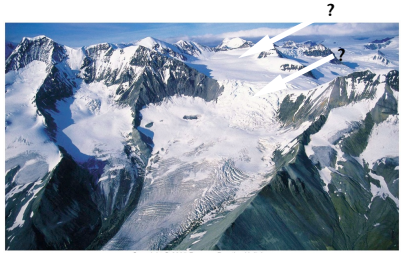

Copyright © 2005 Pearson Prentice Hall, Inc.

11

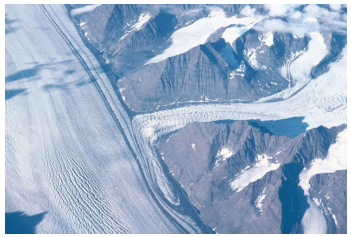

12

Crevasses

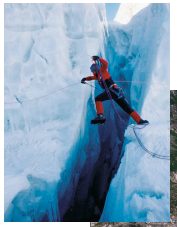

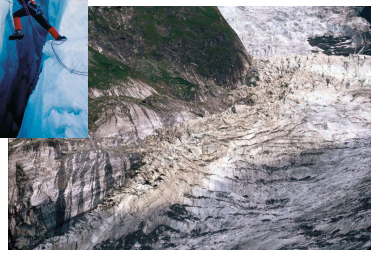

13

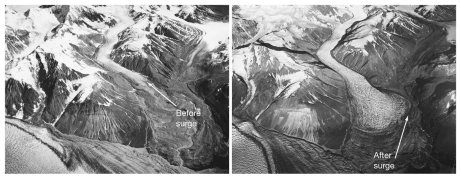

August 1964 August 1965

Copyright © 2005 Pearson Prentice Hall, Inc.

14

Erosional Effects of Valley Glaciers

15

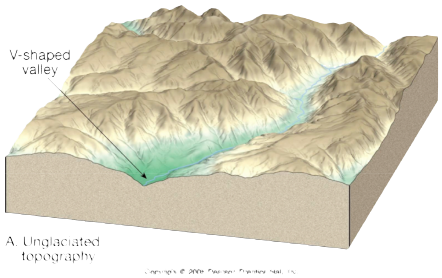

16

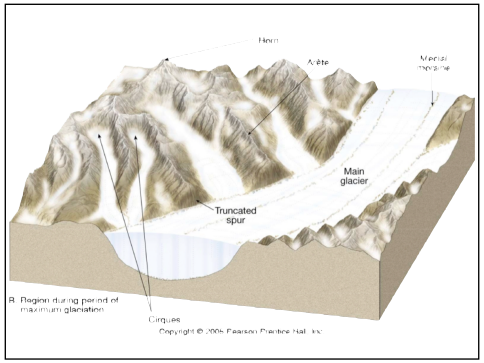
Horn
Arête
Main glacier
Truncated spur
B. Region during period of maximum glaciation
Cirques

17

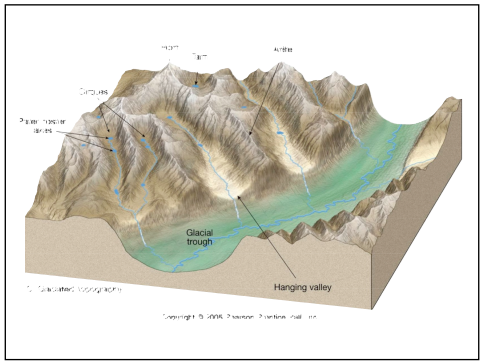
Arête
Glacial trough
Hanging valley

18

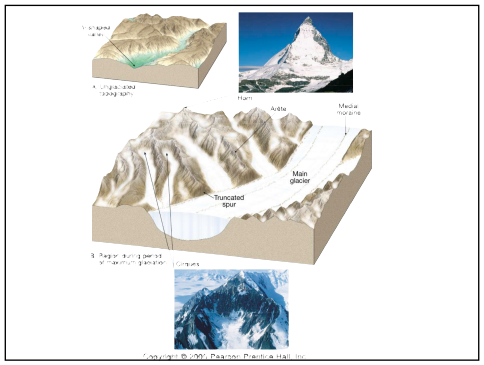
Arête
Main glacier
Truncated spur

19

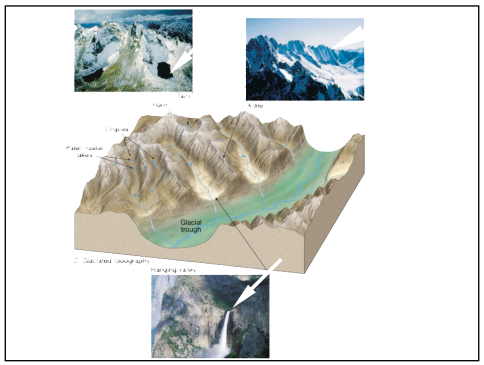
Glacial trough

20

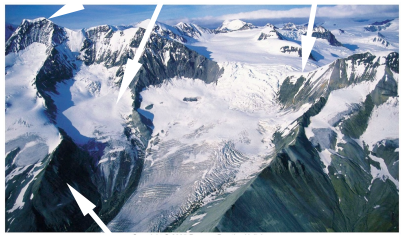

Copyright © 2005 Pearson Prentice Hall, Inc.

21

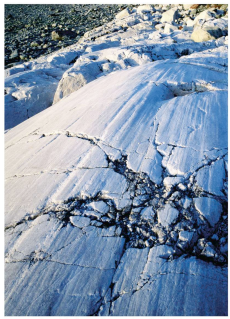

Copyright © 2005 Pearson Prentice Hall, Inc.

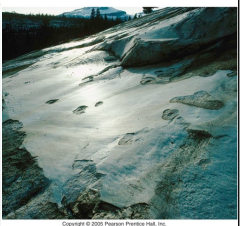

Copyright © 2005 Pearson Prentice Hall, Inc.

22

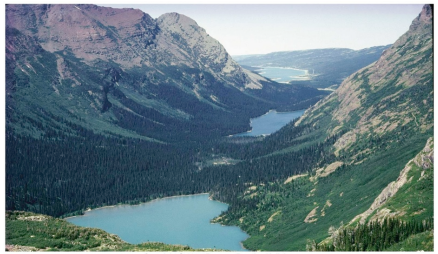

Copyright © 2005 Pearson Prentice Hall, Inc.

23

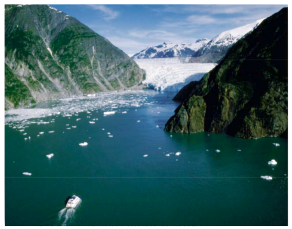

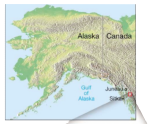

24

Depositional Features of Glaciers

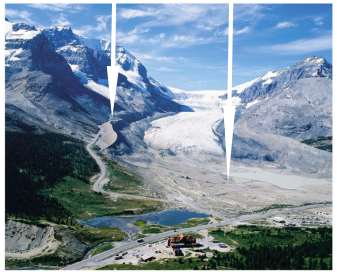

25

Lateral Moraine **Ground Moraine**

Copyright © 2005 Pearson Prentice Hall, Inc.

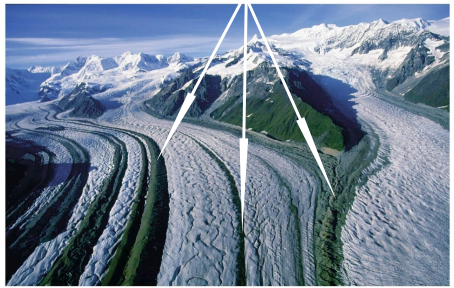

26

Medial Moraine

Copyright © 2005 Pearson Prentice Hall, Inc.

27

Continental Glaciers

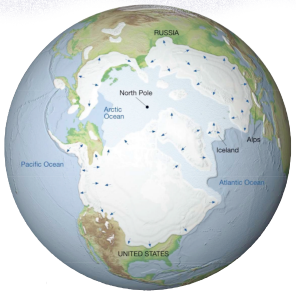

Copyright © 2005 Pearson Prentice Hall, Inc.

28

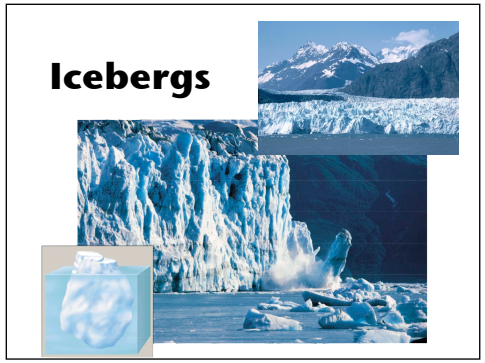
Icebergs

29

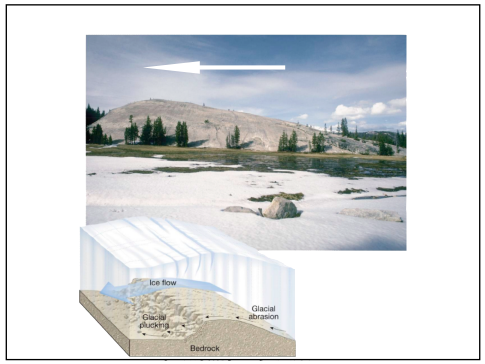
Ice flow
Glacial plucking
Glacial abrasion
Bedrock

30

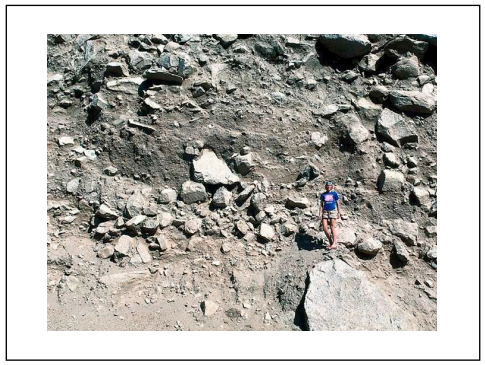

31

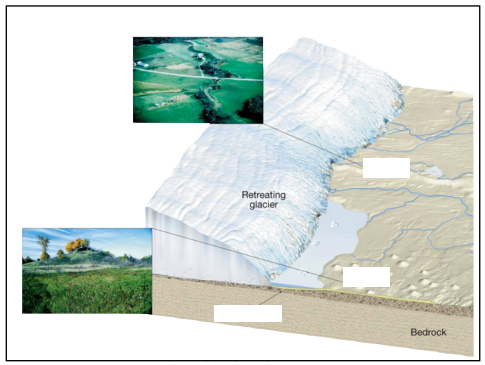
Retreating glacier
Bedrock

32

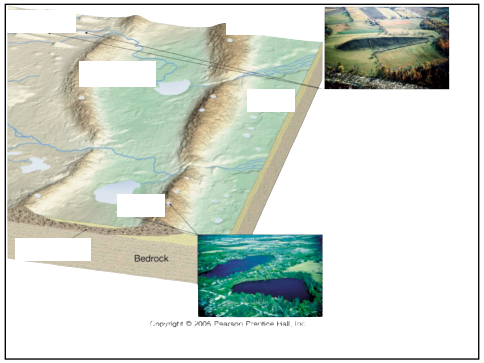

33

Terminal Moraines in the Northeast

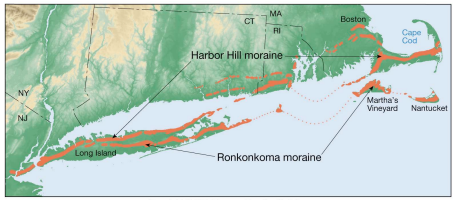

Copyright © 2005 Pearson Prentice Hall, Inc.

34

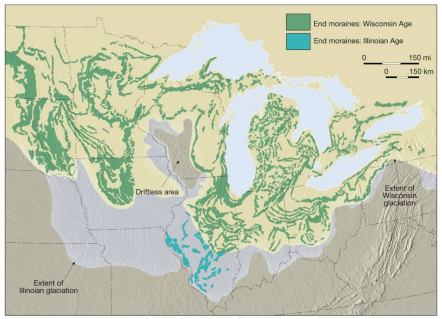

Copyright © 2005 Pearson Prentice Hall, Inc.

35

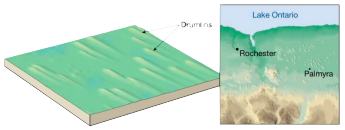

Drumlins

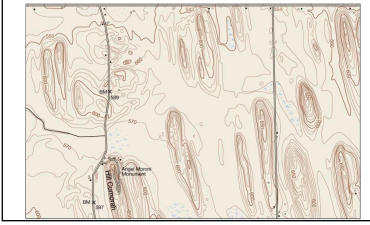

36

Glacial Erratics

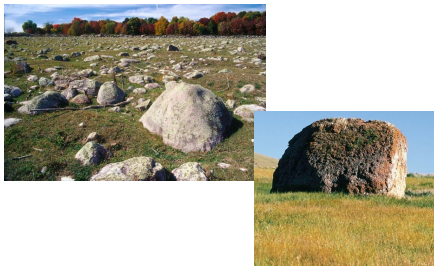

37

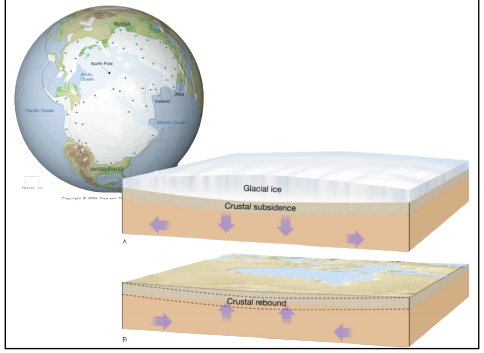

38

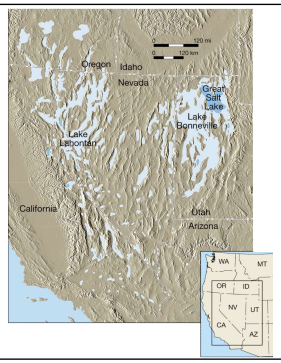

39

How the last major glaciation affected drainages in north central USA.

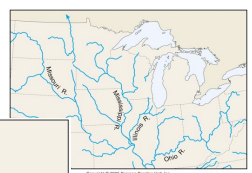

After

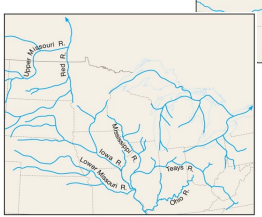

Before

40

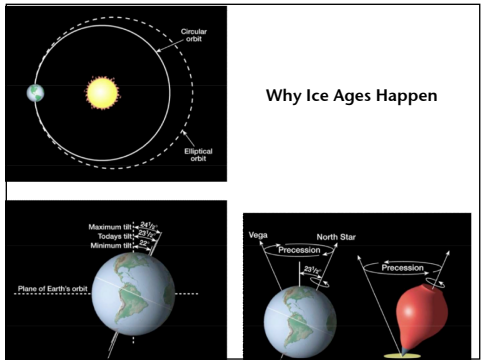

Why Ice Ages Happen

41

Next Lecture

Deserts

42